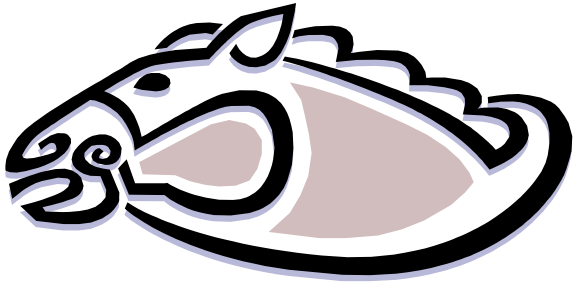

Connecticut 4-H Hippology Junior Station Activity

Write the letter from the answer bank provided on slide that matches the number of the picture – for each station. There is one station per slide. Blank answer sheet is in a separate file called junior station activity blank answer sheet.

All Slides adapted from - https://www.extension.iastate.edu/equine/files/page/files/Cumulative%20Practice%20Hippology%20Stations%202018.pdf

Junior Station 1 Colors

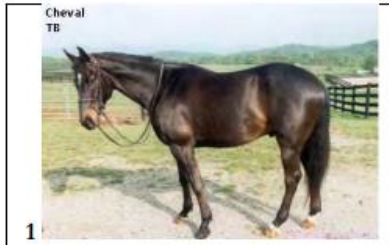

1

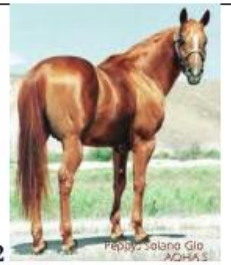
2

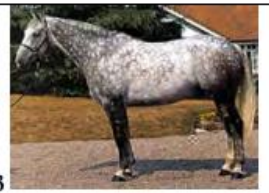
3

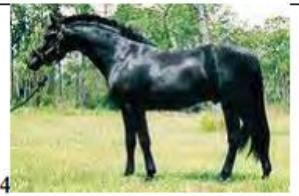
4

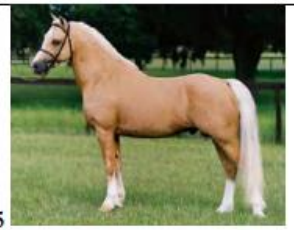
5

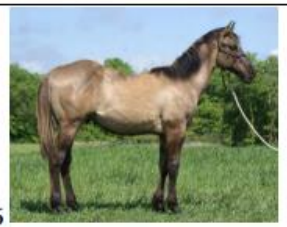
6

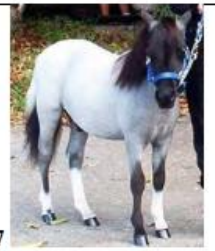
7

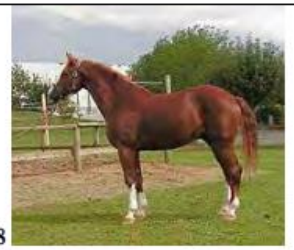
8

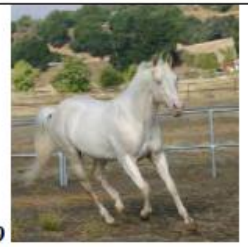
9

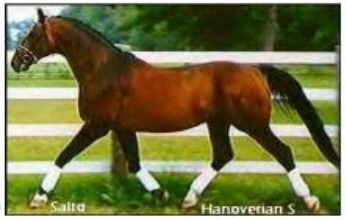

10

MATCH THE HORSE COLOR OR MARKING WITH THE LETTERS BELOW

A	GREY
B	Brown
C	BLACK
D	PERLINO
E	BAY
F	SORREL
G	CHESTNUT
H	BUCKSKIN
I	BLUE ROAN
J	PALOMINO

Junior Station 2 Breeds

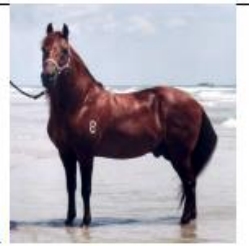
1

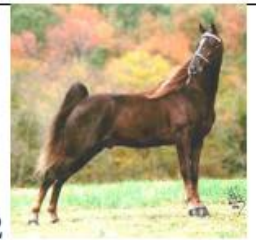
2

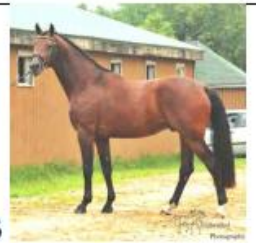
3

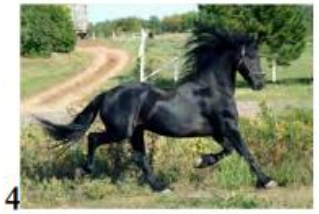
4

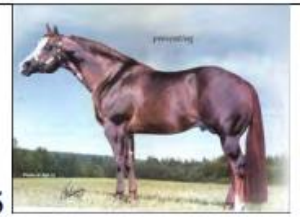
5

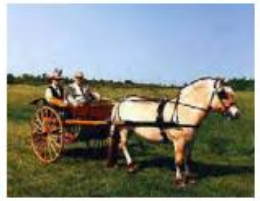
6

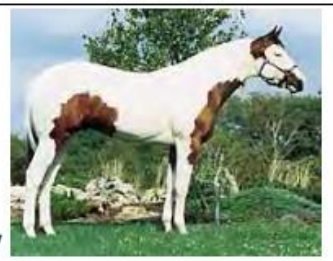
7

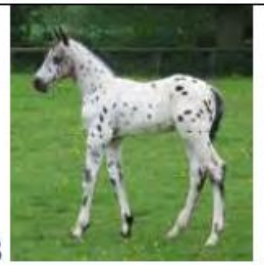
8

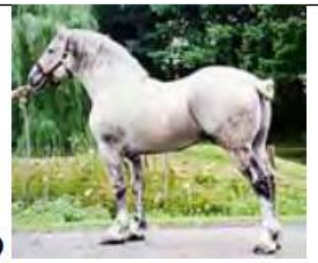
9

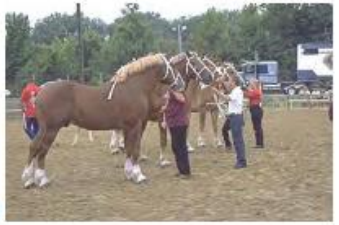
10

Match The Breed Of Horse With The Letters Below

A	PAINT
B	SADDLEBRED
C	PASO FINO
D	APPALOOSA
E	NORWEGIAN FJORD
F	BELGIAN
G	TRAKEHNER
H	PERCHERON
I	FREISIAN
J	QUARTER HORSE

Junior Station 3 Equipment

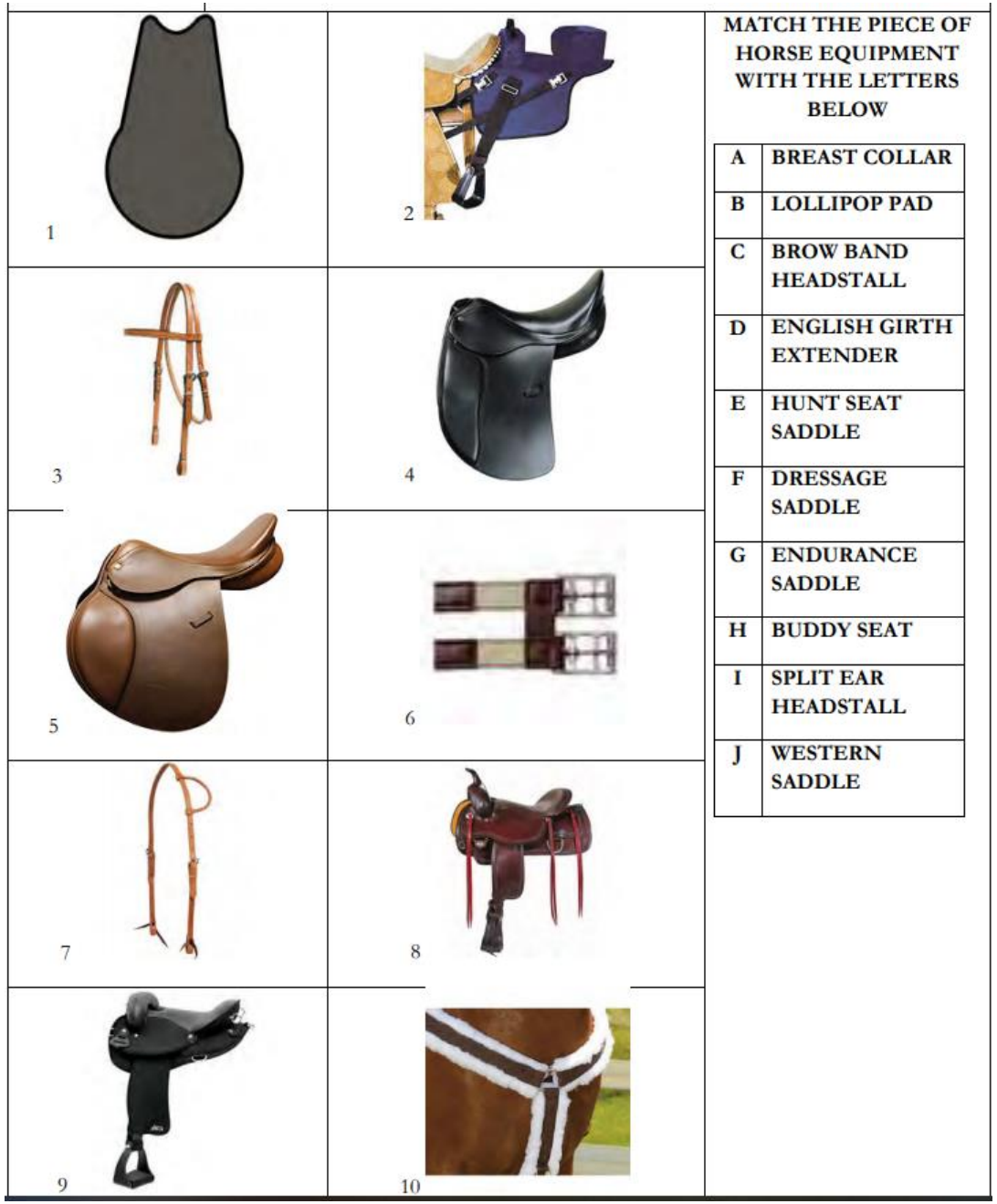

MATCH THE PIECE OF HORSE EQUIPMENT WITH THE LETTERS BELOW

A	BREAST COLLAR
B	LOLLIPOP PAD
C	BROW BAND HEADSTALL
D	ENGLISH GIRTH EXTENDER
E	HUNT SEAT SADDLE
F	DRESSAGE SADDLE
G	ENDURANCE SADDLE
H	BUDDY SEAT
I	SPLIT EAR HEADSTALL
J	WESTERN SADDLE

Junior Station 4 Events

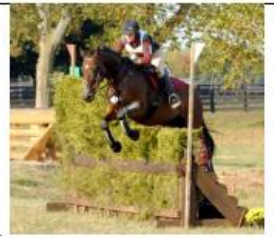
1

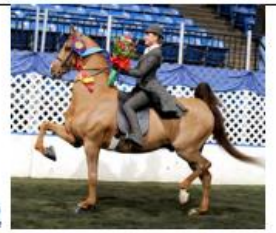
2

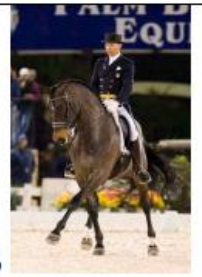
3

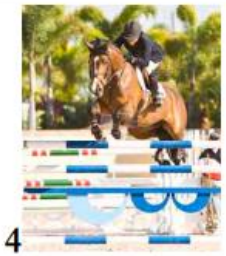
4

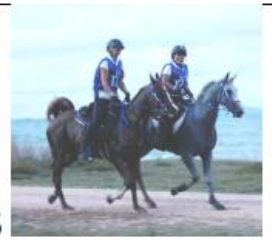
5

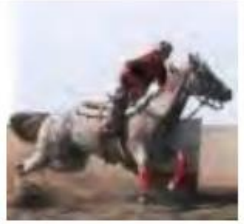
6

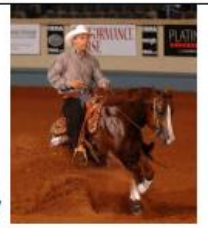
7

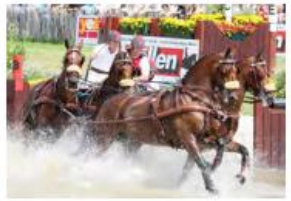
8

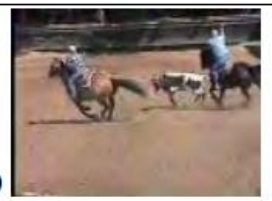
9

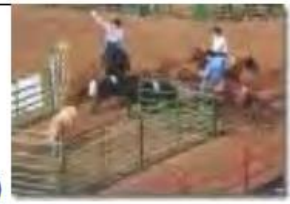
10

MATCH THE HORSE EVENT WITH THE LETTERS BELOW

A	FIVE GAITED
B	COMPETITIVE DRIVING
C	DRESSAGE
D	JUMPING
E	TEAM PENNING
F	CROSS COUNTRY
G	TEAM ROPING
H	ENDURANCE RACE
I	BARREL RACING
J	REINING

Junior Station 5 Markings

1

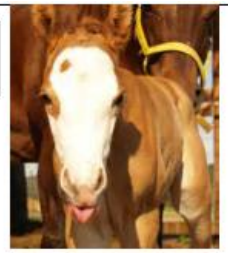

2

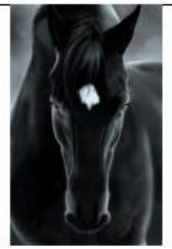

3

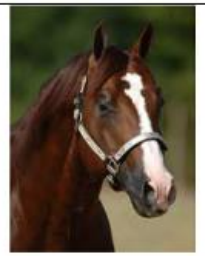

4

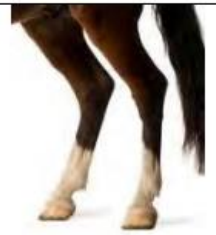

5

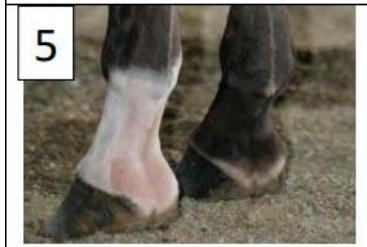

6

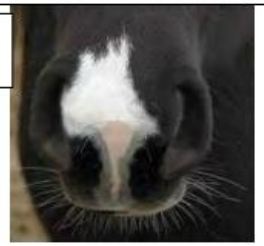

7

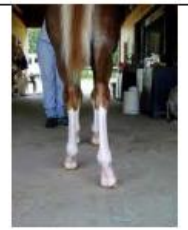

8

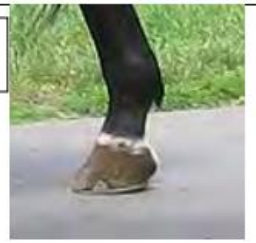

9

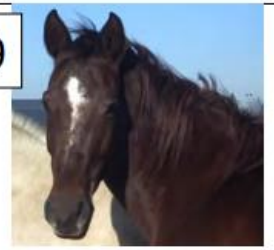

10

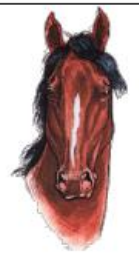

MATCH THE HORSE MARKING WITH THE LETTERS BELOW

A	STAR
B	STAR AND STRIP
C	SNIP
D	BALD
E	BLAZE
F	STRIP
G	CORONET
H	PASTERN
I	SOCK
J	STOCKING

Junior Station 6
External Parts

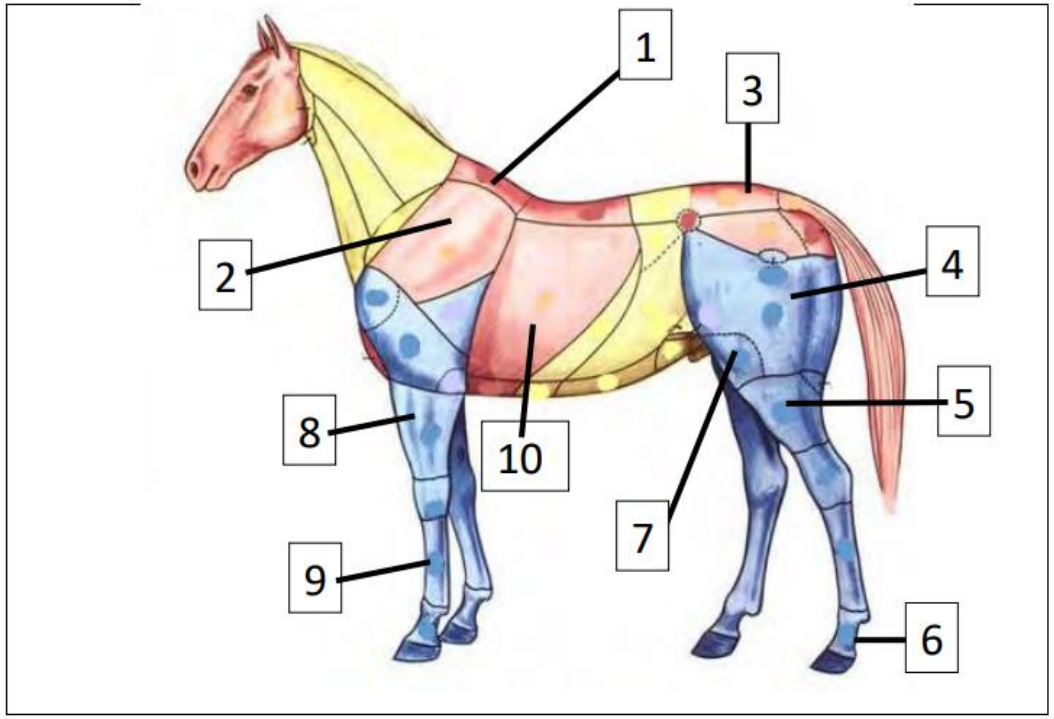

IDENTIFY THE PARTS OF THE HORSE FROM THE FOLLOWING LIST

A	WITHERS	H	GASKIN
B	SHOULDER	I	BARREL
C	THIGH	J	CROUP
D	STIFLE		
E	FOREARM		
F	CANNON		
G	PASTERN		

Junior Station 7 Performance Events

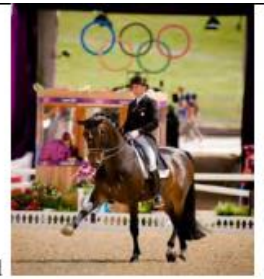
1

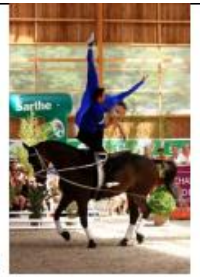
2

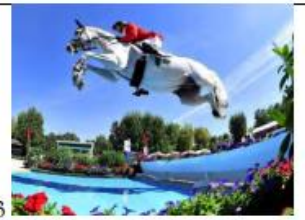
3

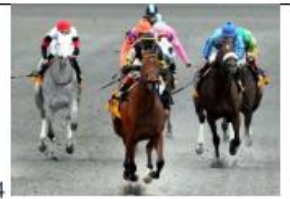
4

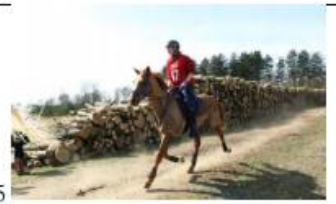
5

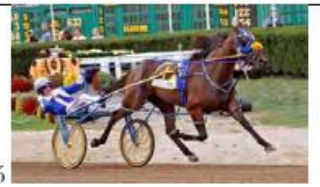
6

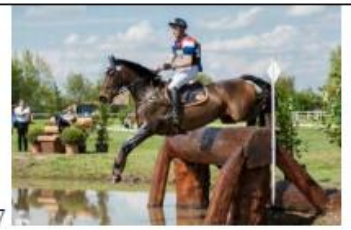
7

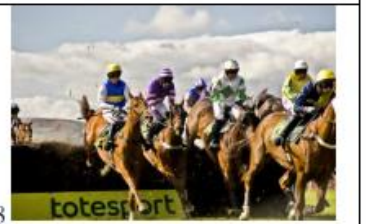

8

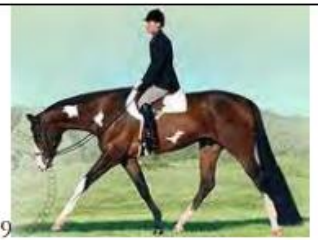
9

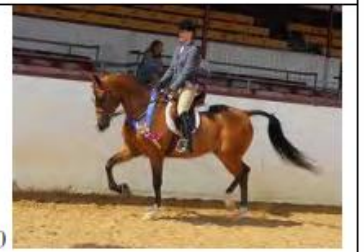
10

IDENTIFY THE PERFORMANCE EVENT FROM THE FOLLOWING LIST

A	STADIUM JUMPING
B	FLAT RACING
C	STEEPLE CHASE
D	ENDURANCE RACE
E	HUNTER UNDER SADDLE
F	VAULTING
G	ENGLISH PLEASURE
H	HARNESS RACING
I	CROSS COUNTRY
J	DRESSAGE

Junior Station 8
Skeletal System

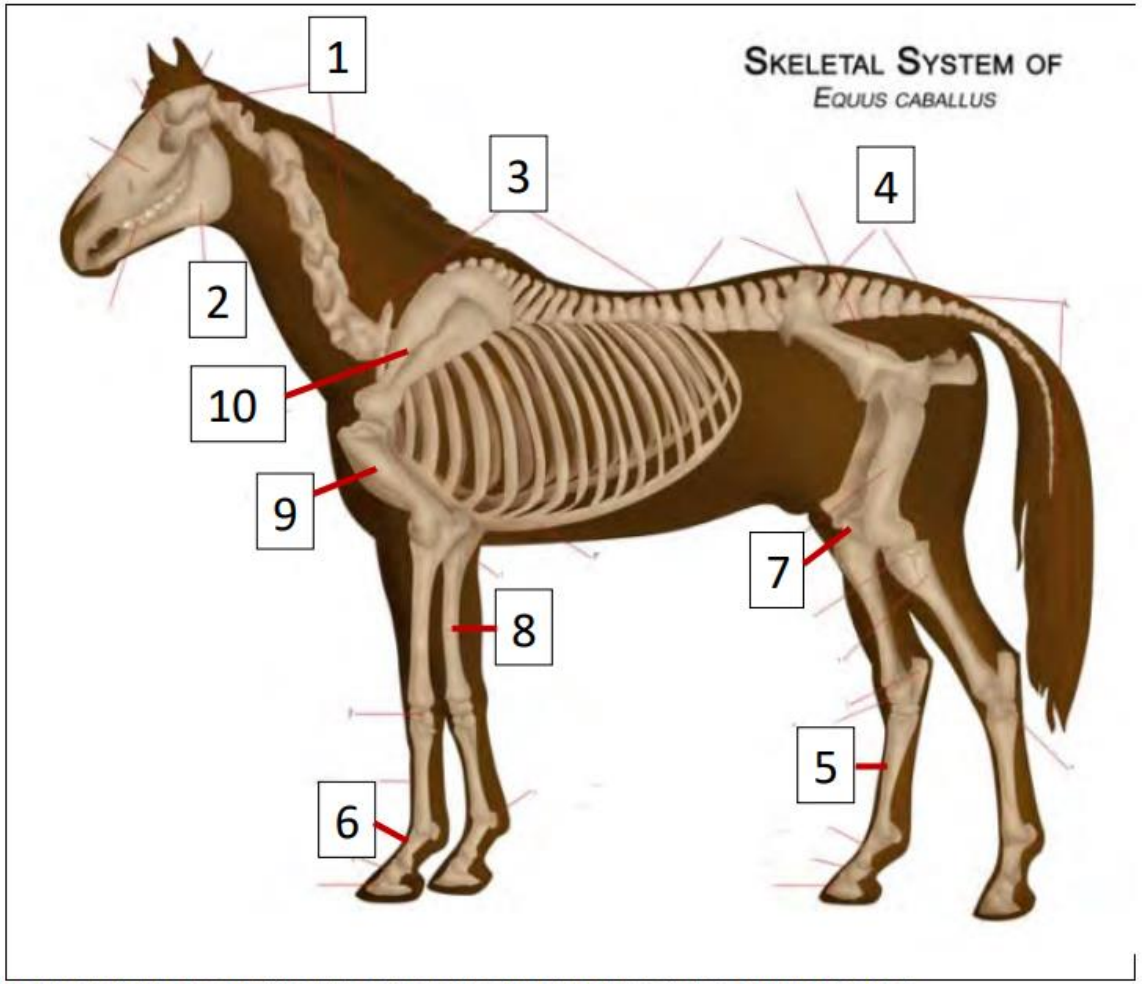

IDENTIFY THE PARTS OF THE SKELETON FROM THE FOLLOWING LIST

A	CERVICAL VERTEBRAE	F	MANDIBLE
B	RADIUS	G	METATARSUS
C	LONG PASTERN BONE	H	THORACIC VERTEBRAE
D	PATELLA	I	SCAPULA
E	SACRUM	J	HUMERUS

Junior Station 9 Careers

1

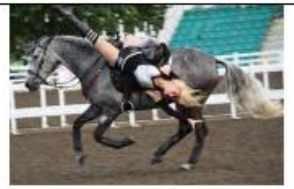

2

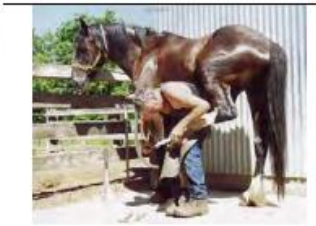

3

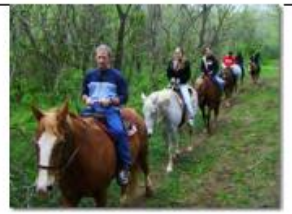

4

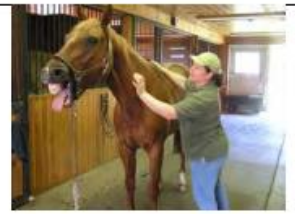

5

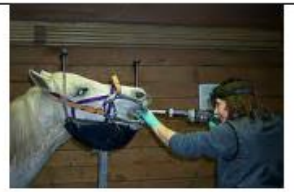

6

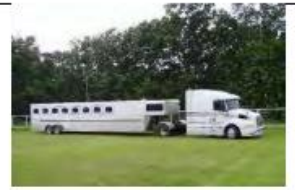

7

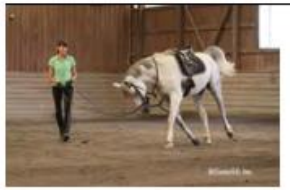

8

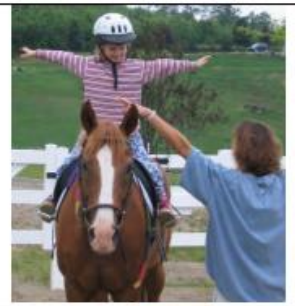

9

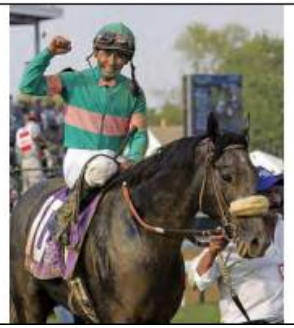

10

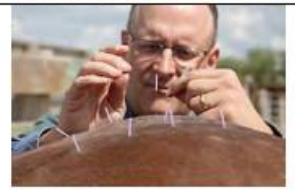

IDENTIFY THE EQUINE CAREERS FROM THE FOLLOWING LIST.

A	FARRIER
B	HORSE HAULING
C	EQUINE ACUPUNCTURIST
D	TRAIL GUIDE
E	RIDING INSTRUCTOR
F	HORSE TRAINER
G	STUNT RIDER
H	JOCKEY
I	EQUINE CHIROPRACTOR
J	VETERINARIAN

Junior Station 10 Conformation

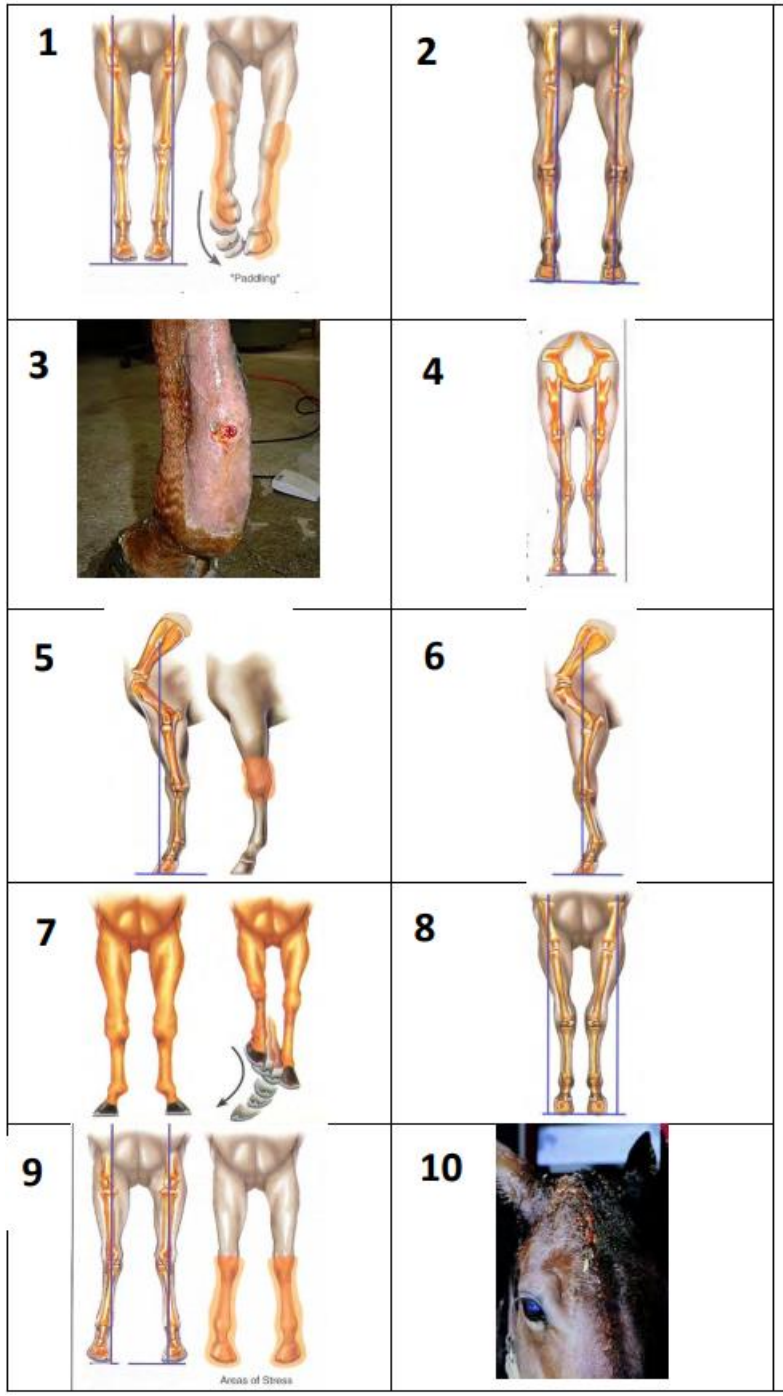

IDENTIFY THE CONFORMATION FAULTS FROM THE FOLLOWING LIST

A	OVER AT THE KNEE
B	TOED OUT
C	BASE NARROW, TOED IN
D	BOWED TENDON
E	PIGEON TOED
F	CALF KNEED
G	POLL EVIL
H	BOW LEGGED
I	BASE WIDE TOED IN
J	COW HOCKED